Read, Write and Compare the Time: 12-Hour and 24-Hour

I can read and record time in both 12-hour and 24-hour formats. (ACMMG110)

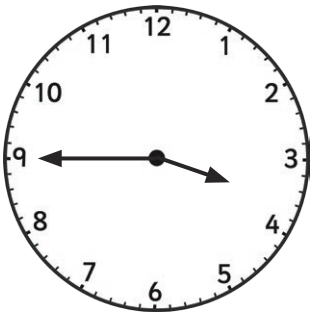

Read the time on these analogue clocks. Write each time in 12-hour and 24-hour formats.

In the morning

_____

_____

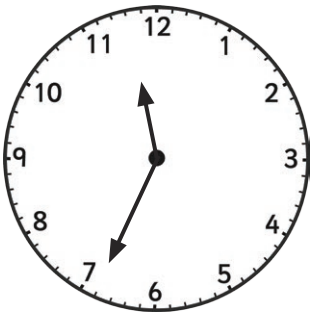

In the evening

_____

_____

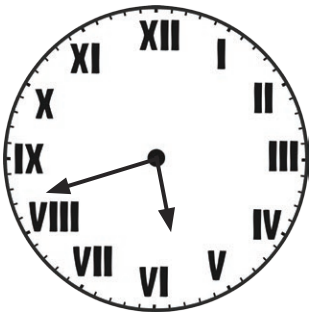

In the afternoon

_____

_____

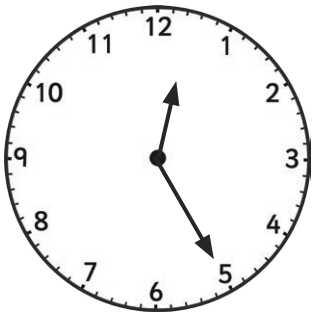

In the early morning

_____

_____

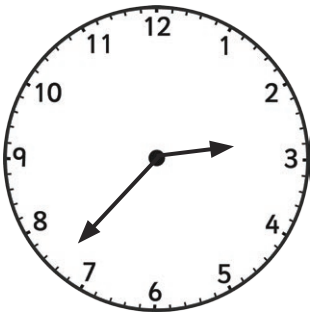

In the afternoon

_____

_____

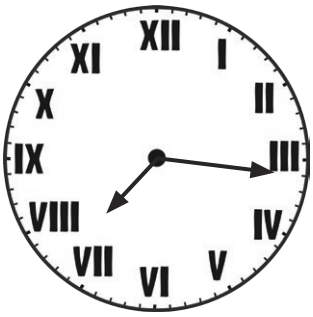

In the morning

_____

_____

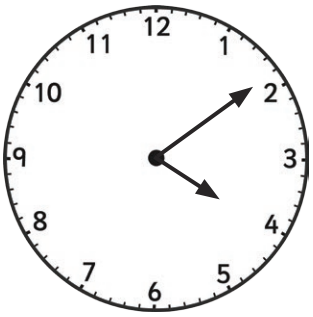

In the morning

_____

_____

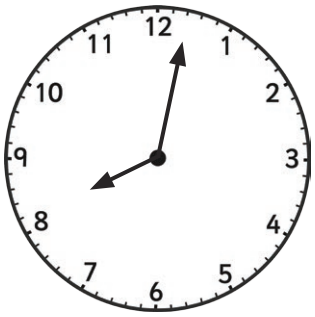

In the evening

_____

_____

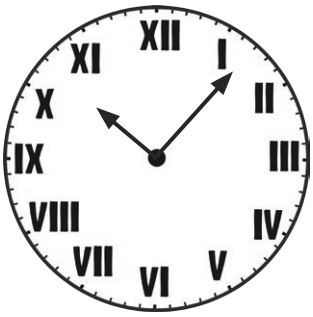

In the morning

_____

_____

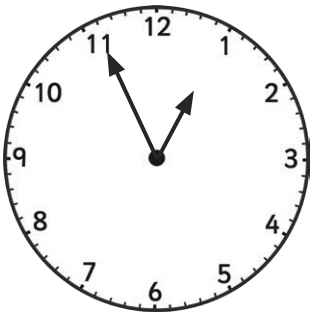

In the afternoon

_____

_____

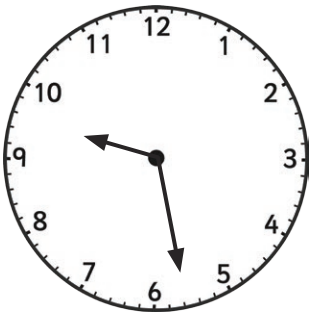

In the evening

_____

_____

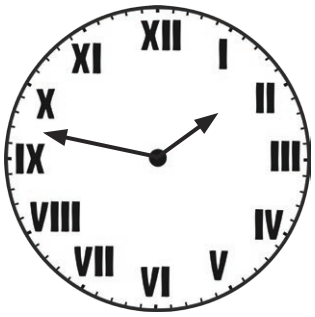

In the afternoon

_____

_____

visit twinkl.com

Read, Write and Compare the Time: Match Analogue to Digital

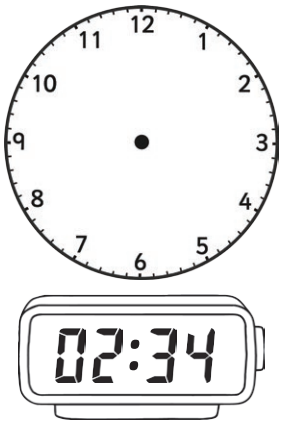

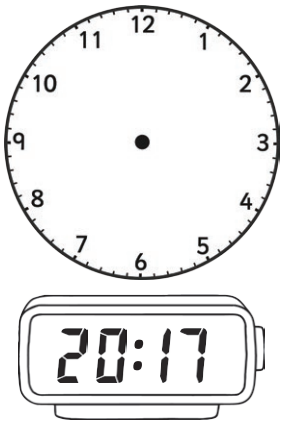

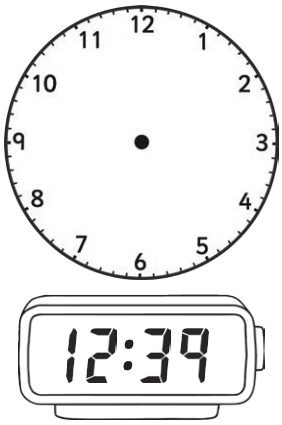

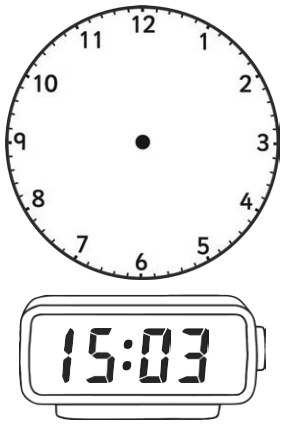

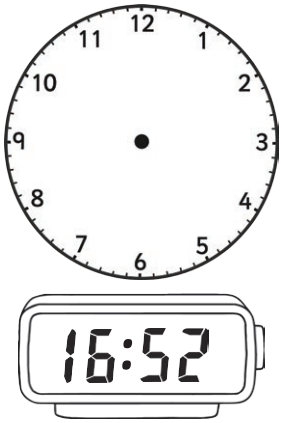

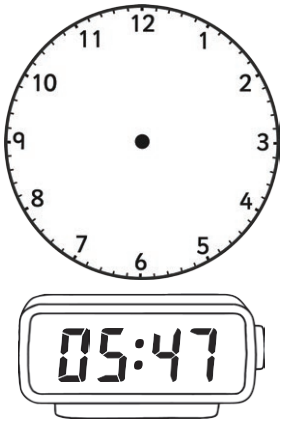

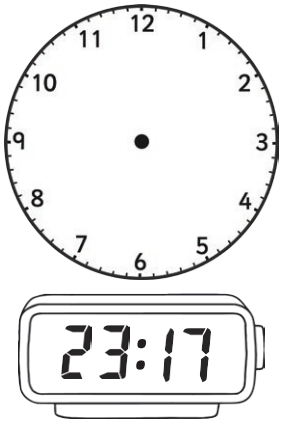

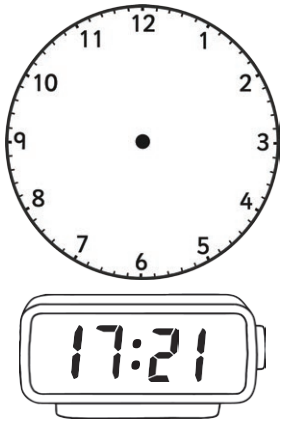

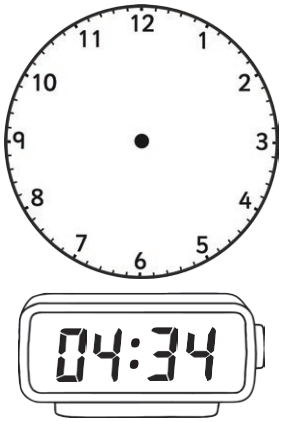

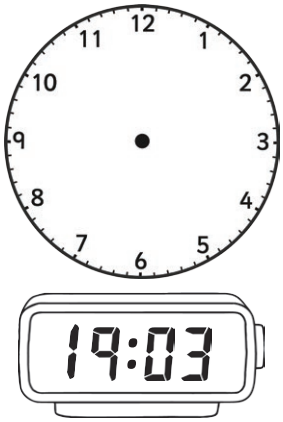

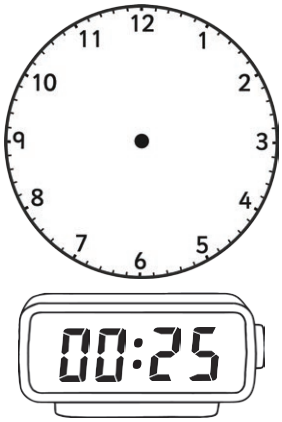

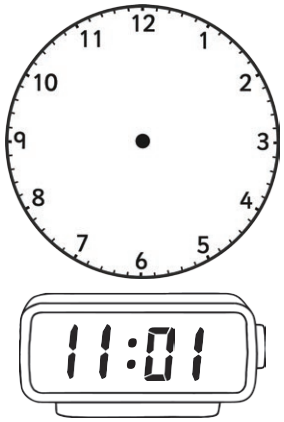

Draw the time on each clock to match the digital time.

visit twinkl.com

Compare the Time: Which Is Earlier?

For each pair of clocks, ring the earlier time.

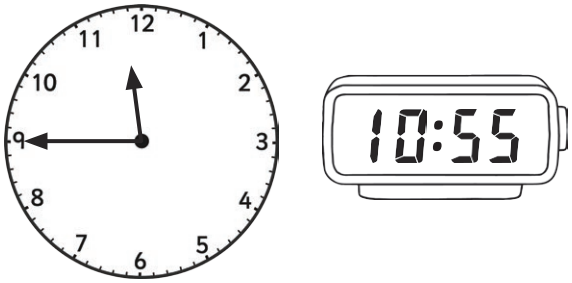

(morning)

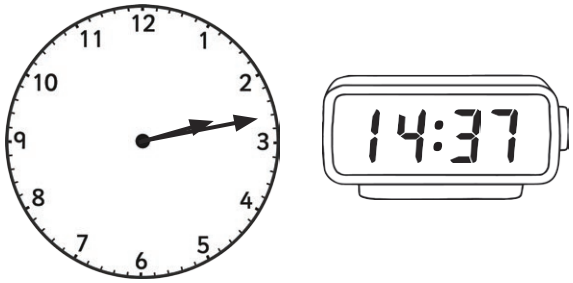

(afternoon)

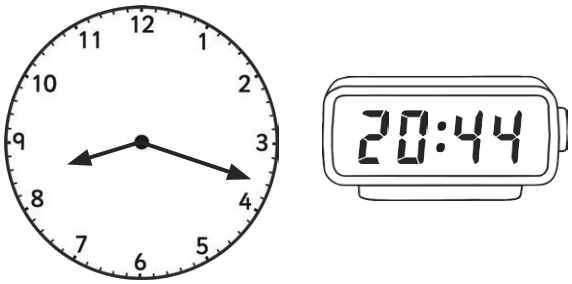

(evening)

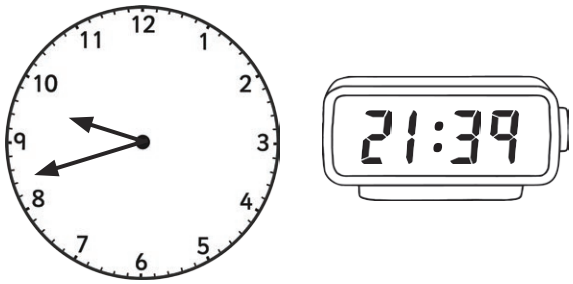

(evening)

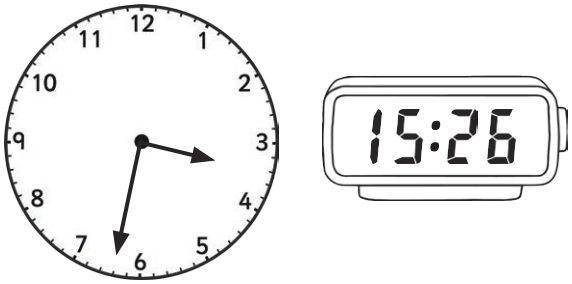

(afternoon)

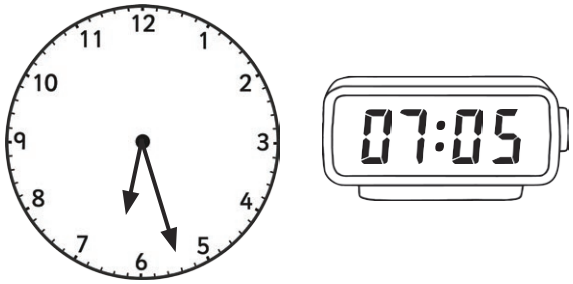

(morning)

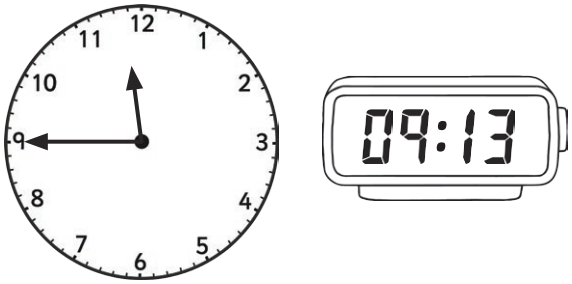

(morning)

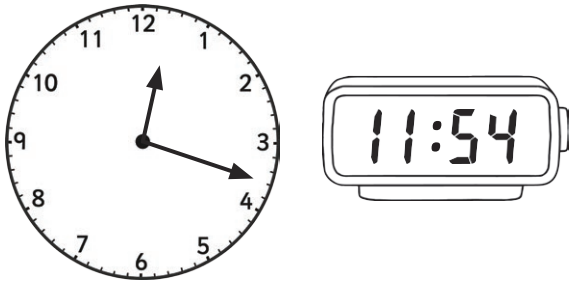

(afternoon)

visit twinkl.com

Read, Write and Compare the Time: 12-Hour and 24-Hour Answers

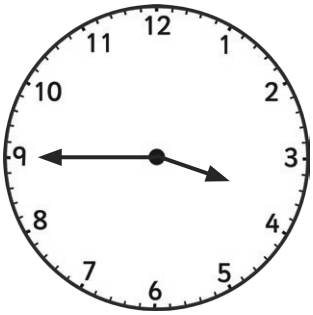

Read the time on these analogue clocks. Write each time in 12-hour and 24-hour formats.

In the morning
3:45 a.m.
03:45

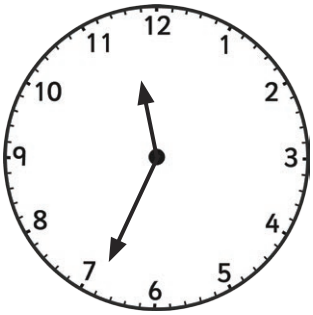

In the evening
11:34 p.m.
23:34

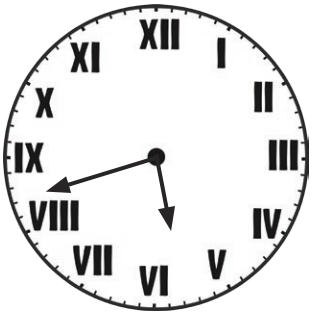

In the afternoon
5:42 p.m.
17:42

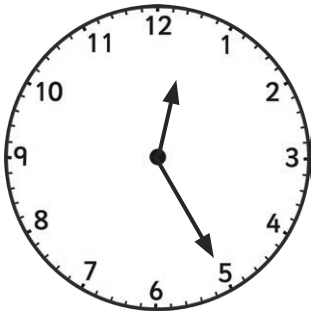

In the early morning
12:25 a.m.
00:25

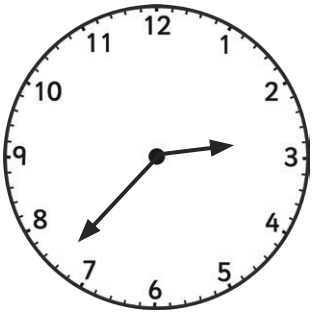

In the afternoon
2:37 p.m.
14:37

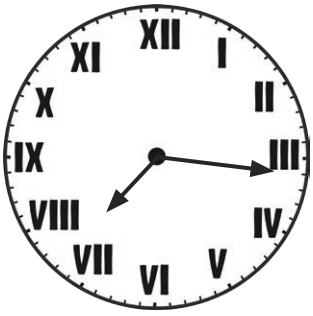

In the morning
7:16 a.m.
07:16

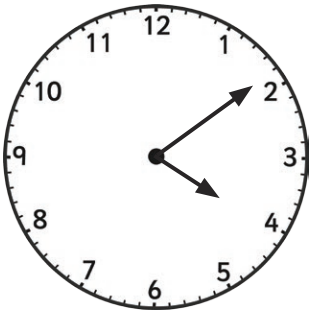

In the morning
4:09 a.m.
04:09

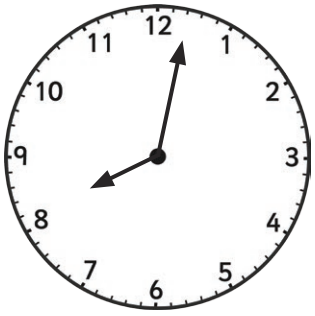

In the evening
8:02 p.m.
20:02

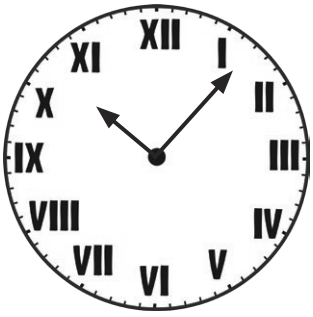

In the morning
10:07 a.m.
10:07

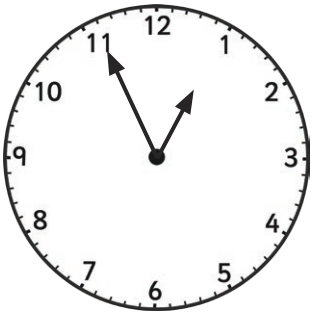

In the afternoon
12:56 p.m.
12:56

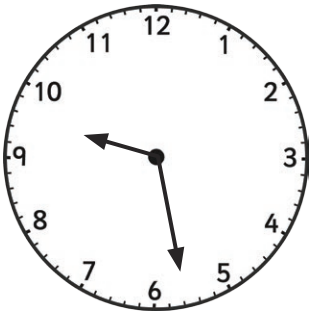

In the evening
9:28 p.m.
21:28

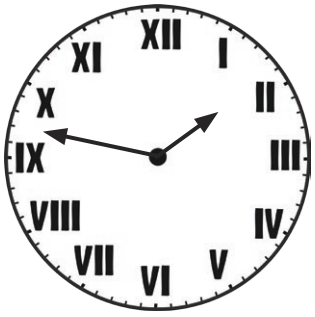

In the afternoon
1:47 p.m.
13:47

Read, Write and Compare the Time: Match Analogue to Digital Answers

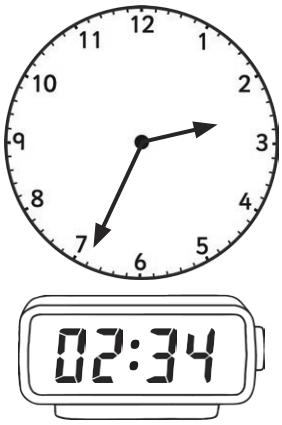

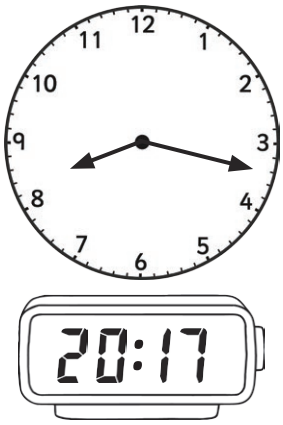

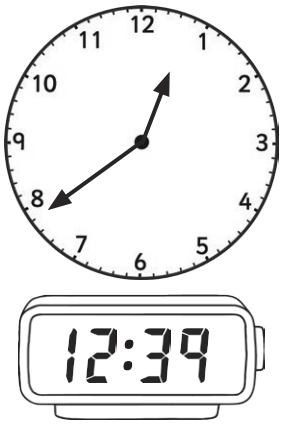

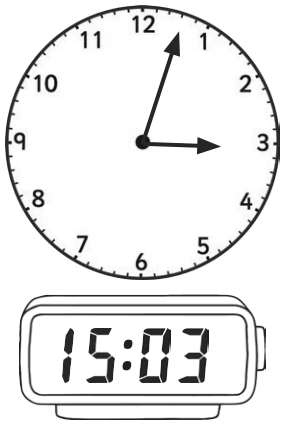

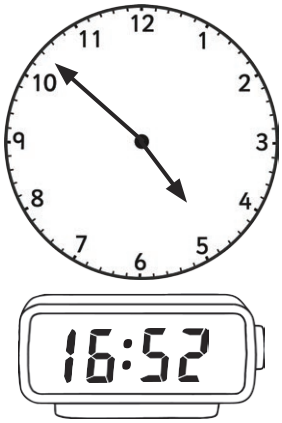

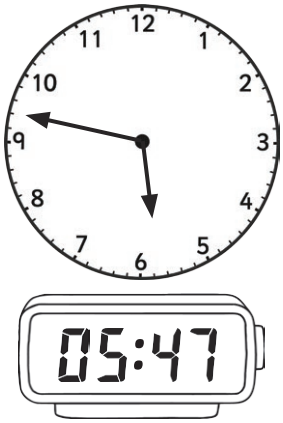

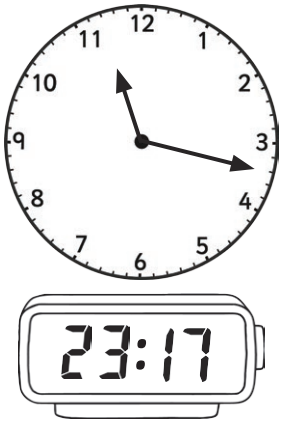

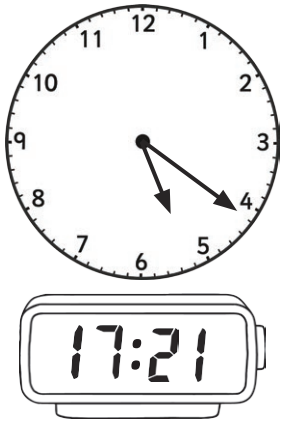

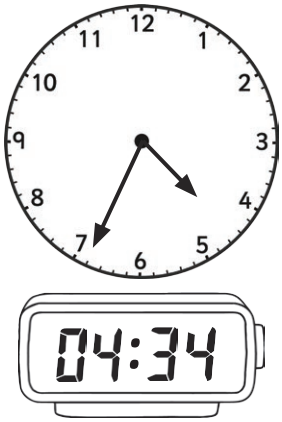

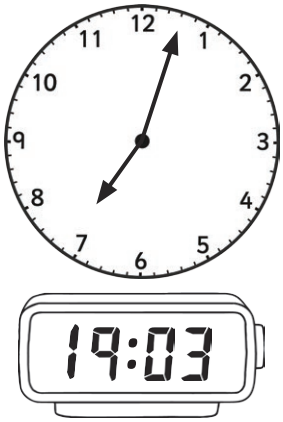

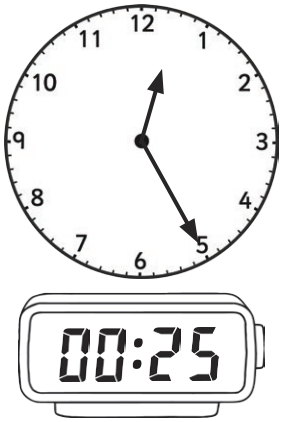

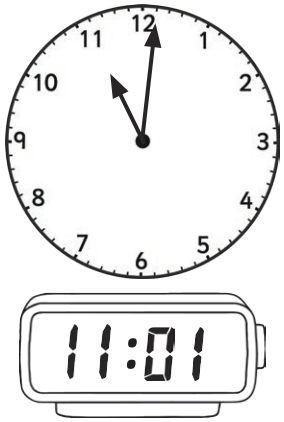

Draw the time on each clock to match the digital time.

Compare the Time: Which Is Earlier? Answers

For each pair of clocks, ring the earlier time.

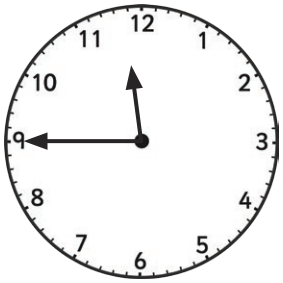

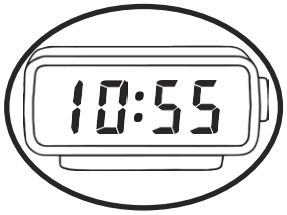

(morning)

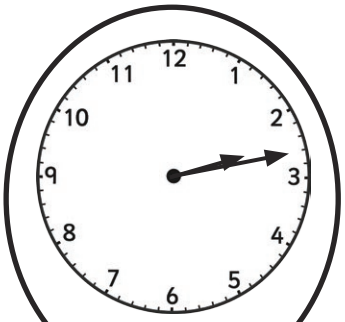

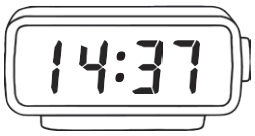

(afternoon)

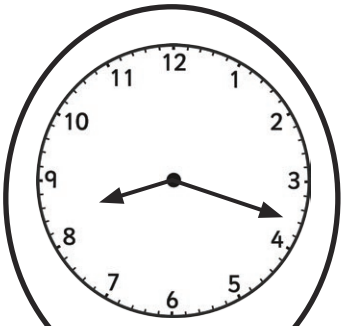

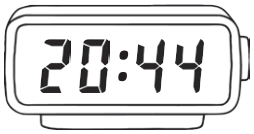

(evening)

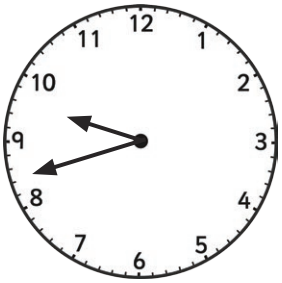

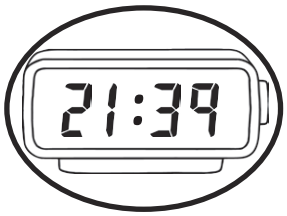

(evening)

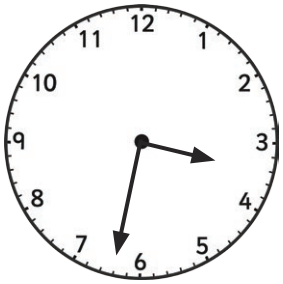

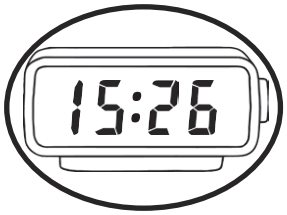

(afternoon)

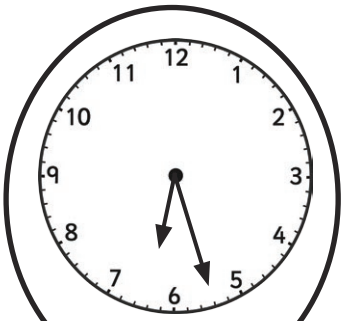

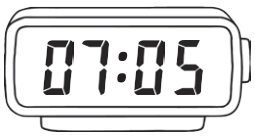

(morning)

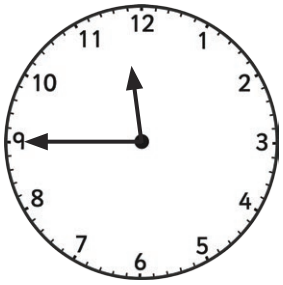

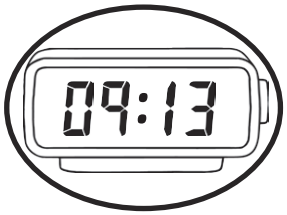

(morning)

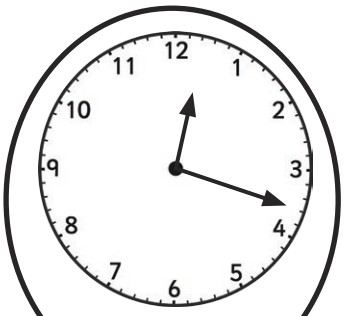

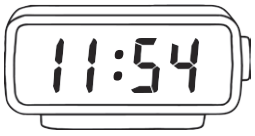

(afternoon)